VIDYA BHAWAN BALIKA VIDYA PITH

CLASS – 5 DATE – 09.01.22

SUB- MATHS C. T – PRAGYA

BASED ON N.C.E.R.T PATTERN

CH – DATA HANDLING

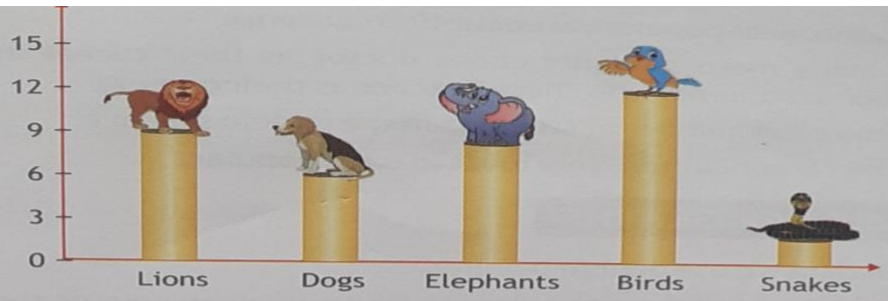

- The students of class 5 were given their choice Of animals to research for a project in science . The result of their choice were displayed with The help of a bar graph . Look at the bar graph Given below and answer the questions that follow :

(a) Which is the most popular topic ?

(b) Which is the least popular topic ?

(c) The number of students who chose dogs and snakes is equal to the numb of students who chose what other topic ?

(d) What is the total number of students in the class ?

(e) Express the number of students who chose snakes as a fraction of t strength of the whole class.

6.

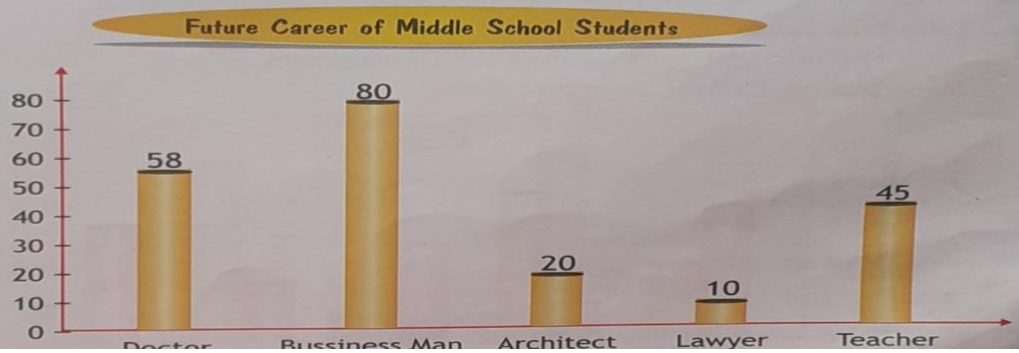

The following graph shows the choice of future careers of middle school studen of a school. Use the bar graph to answer the questions given below.

(a) Name the most popular career option chosen.

(b) How many more students chose doctor as their career option than the number of students who chose Teacher as their career ?

(c) Find the total number of students in the middle school ?

(d) List the career chosen from most to least popular.

DOUBLE BAR GRAPHS